Cambridge International Examinations
Cambridge International General Certificate of Secondary Education

GEOGRAPHY **0460/42**

Paper 4 Alternative to Coursework **February/March 2018**

INSERT

1 hour 30 minutes

2100717175-I

READ THESE INSTRUCTIONS FIRST

The Insert contains Figs. 1.4 and 1.5 and Tables 1.1, 1.2, 1.3 and 1.4 for Question 1, and Figs. 2.1 and 2.5 and Tables 2.1, 2.2 and 2.3 for Question 2.

The Insert is **not** required by the Examiner.

This syllabus is approved for use in England, Wales and Northern Ireland as a Cambridge International Level 1/Level 2 Certificate.

This document consists of **12** printed pages.

DC (LK/FC) 145003/5
© UCLES 2018

CAMBRIDGE International Examinations

https://xtremepape.rs/

Table 1.1 for Question 1

Measurements at site 5

Distance from left bank (m)	Depth (m)
0	0.06
0.5	0.10
1	0.13
1.5	0.22
2	0.23
2.5	0.23
3	0.21
3.5	0.20
4	**0.20**
4.5	**0.13**
5	0.13
5.5	0.12
6	0.09
Mean (average)	0.16

© UCLES 2018

https://xtremepape.rs/

Table 1.2 for Question 1

Results of the six sites

Site number	Distance from source (km)	Width (m)	Mean (average) depth (m)	Cross sectional area (m^2)
1	1.9	3.27	0.09	0.29
2	4.9	3.71	0.17	0.63
3	11.5	8.25	0.30	2.48
4	14.5	13.25	0.28	3.71
5	16.5	**6.00**	**0.16**	0.96
6	19.4	5.06	0.35	**1.77**

© UCLES 2018

https://xtremepape.rs/

Fig. 1.4 for Question 1

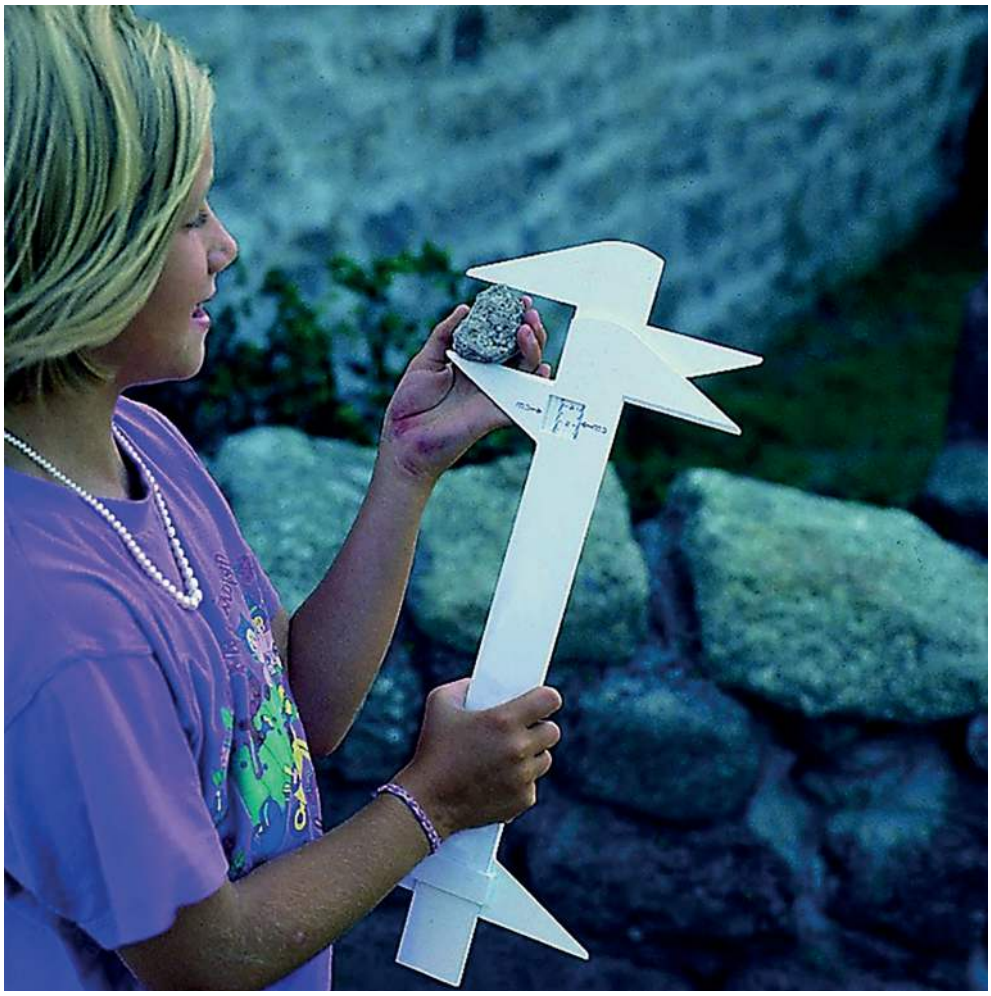

https://xtremepape.rs/

Fig. 1.5 for Question 1

Power's Scale of Roundness

	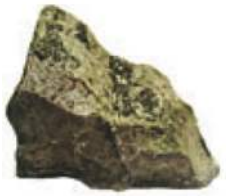	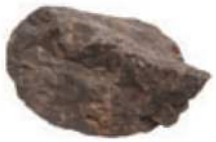	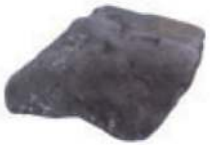	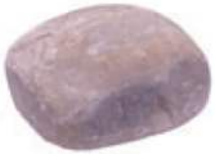	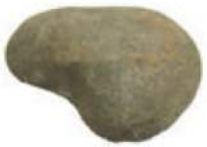	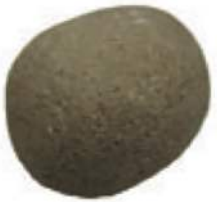
Description	very angular	angular	slightly angular	slightly rounded	rounded	very rounded
Roundness score	1	2	3	4	5	6

© UCLES 2018

https://xtremepape.rs/

Table 1.3 for Question 1

Results of site 3

Pebble number	Length of pebble long axis (mm)	Pebble roundness score
1	20	3
2	17	5
3	35	4
4	43	2
5	24	3
6	38	2
7	45	3
8	23	3
9	74	2
10	75	4
11	58	4
12	52	4
13	24	4
14	33	3
15	101	5
16	122	3
17	58	4
18	32	4
19	34	3
20	35	4
Average	47.15	3.45

© UCLES 2018

https://xtremepape.rs/

Table 1.4 for Question 1

Mean (average) pebble length and pebble roundness

Site Number	Mean (average) pebble length (mm)	Mean (average) pebble roundness score
1	82.45	2.75
2	72.75	2.95
3	47.15	3.45
4	56.12	3.65
5	**43.95**	**3.58**
6	32.75	3.70

https://xtremepape.rs/

Fig. 2.1 for Question 2

Migration questionnaire

Age group:

16–30 ☐ ..... ☐ ..... ☐ 61–75 ☐

Gender: Male ☐ Female ☐

1. What is the most important reason why you migrated to Cairo?

   higher wages ☐

   regular work ☐

   marriage ☐

   more exciting lifestyle ☐

   support family back home ☐

   accompany wife/husband/partner ☐

2. Did you migrate to Cairo from a rural area or an urban area?

   rural area ☐

   urban area ☐

Thank you for your help and time.

https://xtremepape.rs/

Table 2.1 for Question 2

Results of Question 1 in the questionnaire: What is the most important reason why you migrated to Cairo?

Most important reason for migration	Percentage of males	Percentage of females
higher wages	36	10
regular work	32	12
marriage	3	30
more exciting lifestyle	4	3
support family back home	18	**4**
accompany wife/husband/partner	7	**41**

https://xtremepape.rs/

Table 2.2 for Question 2

Results of Question 2 in the questionnaire: Did you migrate to Cairo from a rural area or an urban area?

Type of area which people migrated from	Percentage of males	Percentage of females
rural	66	52
urban	**34**	48

https://xtremepape.rs/

Table 2.3 for Question 2

Migrants going from Egypt to other areas of the world

Area	Number of migrants
Saudi Arabia	977 000
Libya	**431 029**
Jordan	**287 353**
Kuwait	229 882
United Arab Emirates	201 147
North America	373 559
Europe	316 088
Australasia	57 734
Total	2 873 792

https://xtremepape.rs/

Fig. 2.5 for Question 2

Main areas to which Egyptians migrated

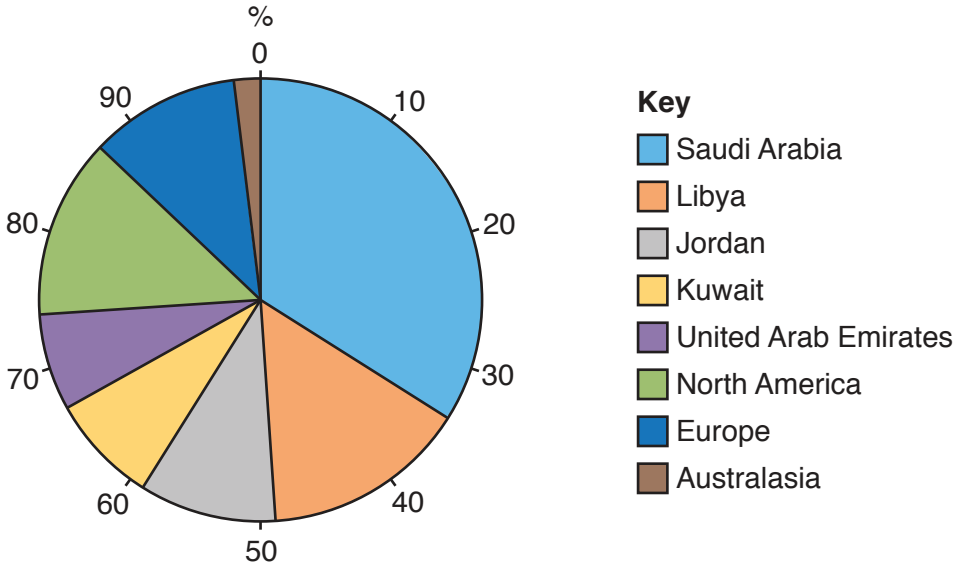

Permission to reproduce items where third-party owned material protected by copyright is included has been sought and cleared where possible. Every reasonable effort has been made by the publisher (UCLES) to trace copyright holders, but if any items requiring clearance have unwittingly been included, the publisher will be pleased to make amends at the earliest possible opportunity.

To avoid the issue of disclosure of answer-related information to candidates, all copyright acknowledgements are reproduced online in the Cambridge International Examinations Copyright Acknowledgements Booklet. This is produced for each series of examinations and is freely available to download at www.cie.org.uk after the live examination series.

Cambridge International Examinations is part of the Cambridge Assessment Group. Cambridge Assessment is the brand name of University of Cambridge Local Examinations Syndicate (UCLES), which is itself a department of the University of Cambridge.

© UCLES 2018

https://xtremepape.rs/